Name: _____

SCHOLASTIC News

Reading a Bar Graph

Picking Pumpkin Foods

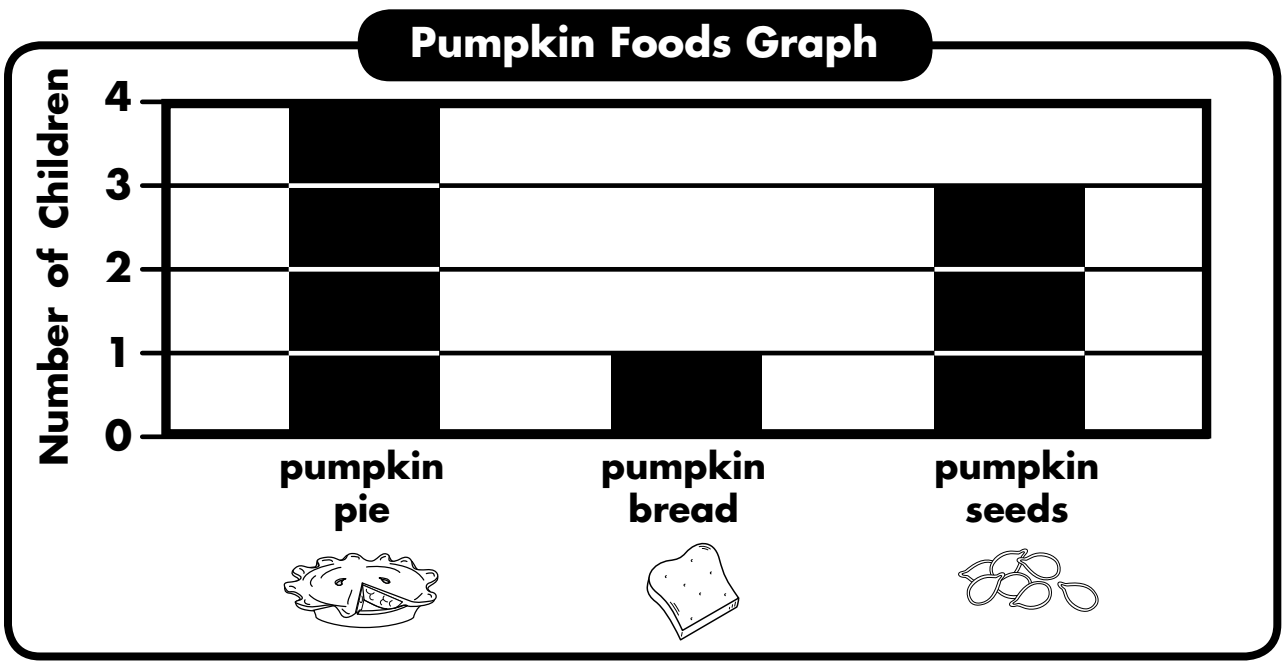

The children in one class chose their favorite pumpkin foods. Look at the graph. Then fill in the bubbles for the correct answers below.

1. How many children chose 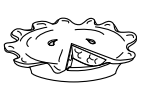 **pumpkin pie ?**

○ 1 ○ 3 ○ 4

2. How many children chose 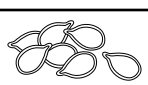 **pumpkin seeds ?**

○ 1 ○ 3 ○ 4

3. Which kind of food did more children choose?

○ pumpkin pie 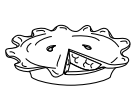 ○ pumpkin seeds 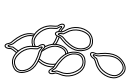

BRAIN BUILDER

How many children chose pumpkin bread 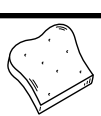 and pumpkin seeds 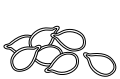 altogether? _____

©2009 by Scholastic Inc. Teachers may make copies of this page to distribute to their students.