**1.**

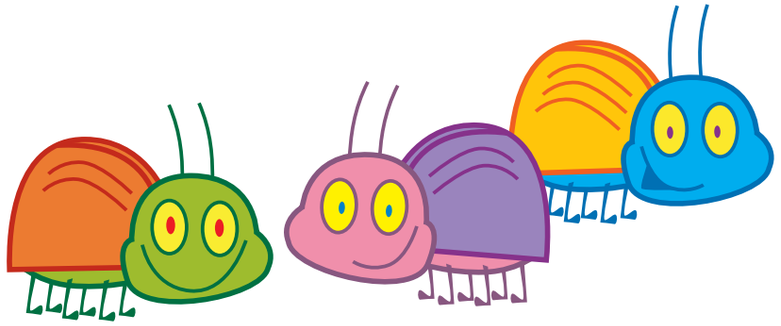

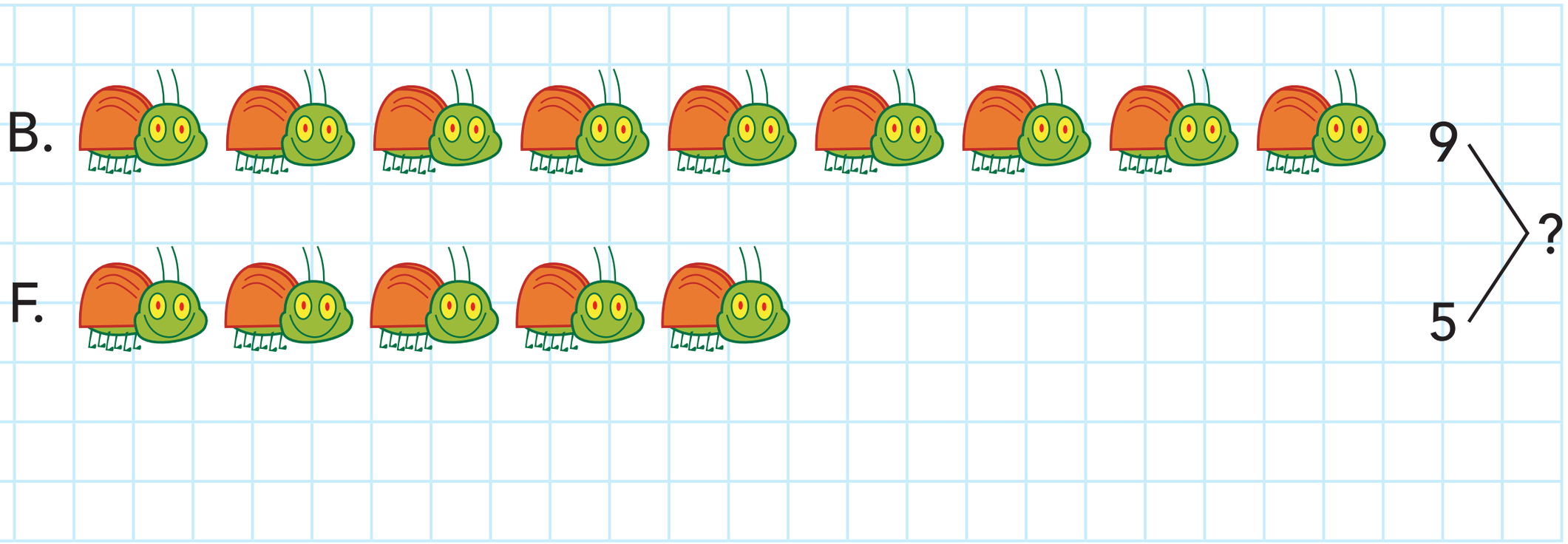

Bizzy found 9 bongo beetles.
Fizzy found 5 bongo beetles.
How many beetles did they find in all?

9 + 5 = _____

They found _____ bongo beetles in all.



Problem Solved: Bar Model Math (Grade 2) © Scholastic Inc.

**2.**

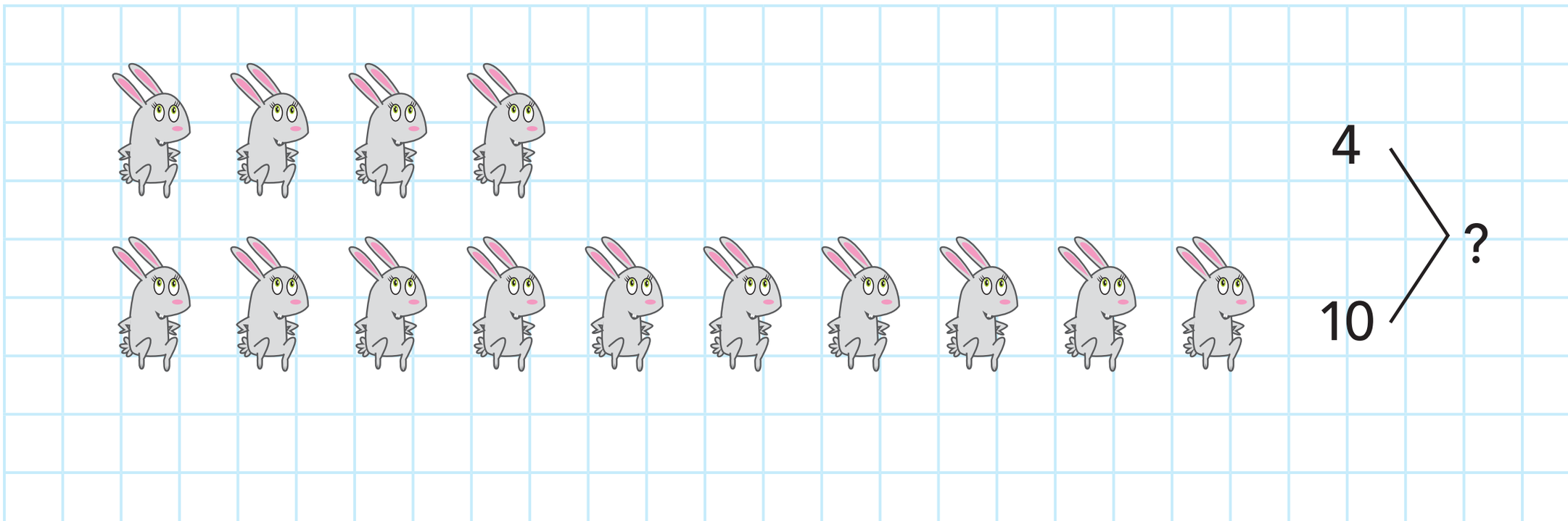

Felix saw 4 robo-bunnies hopping down the street. Then he saw 10 more robo-bunnies join them. How many robo-bunnies are hopping now?

4 + 10 = _____

There are _____ robo-bunnies hopping now.



Problem Solved: Bar Model Math (Grade 2) © Scholastic Inc.

**3.** Tina ate 10 purple peas. Then she ate 6 more purple peas. How many purple peas did she eat altogether?

10 + 6 = _____

Tina ate _____ purple peas altogether.



Problem Solved: Bar Model Math (Grade 2) © Scholastic Inc.

**4.**

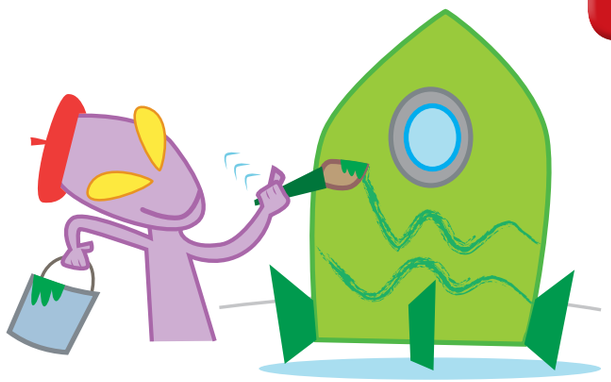

Riz painted 5 spaceships green.
He painted 7 spaceships red.
How many spaceships did Riz paint in all?

5 + 7 = _____

Riz painted _____ spaceships in all.



Problem Solved: Bar Model Math (Grade 2) © Scholastic Inc.