45.

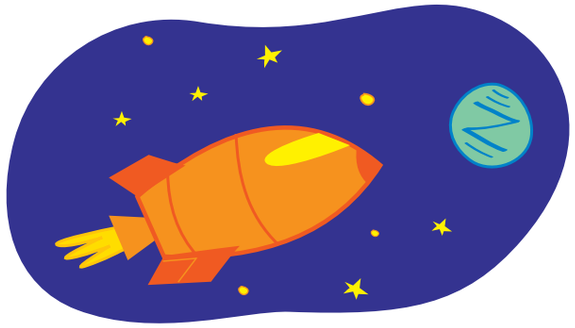

Planet Zebo has 65 spaceships. Planet Zing has 27 spaceships. How many more spaceships does Planet Zebo have than Planet Zing?

65 – 27 = _____

Planet Zebo has _____ more spaceships than Planet Zing.

Problem Solved: Bar Model Math (Grade 2) © Scholastic Inc.

46. There were 81 birds sitting on a giant robot.
When he sneezed, 66 birds flew off.
How many birds were still on the giant robot?

81 – 66 = _____

There were _____ birds still on the giant robot.

Problem Solved: Bar Model Math (Grade 2) © Scholastic Inc.

47. There were 76 barrels of Jungle Juice.
18 barrels were empty. The rest were full.
How many barrels were full?

76 – 18 = _____

There were _____ full barrels.

Problem Solved: Bar Model Math (Grade 2) © Scholastic Inc.

48.

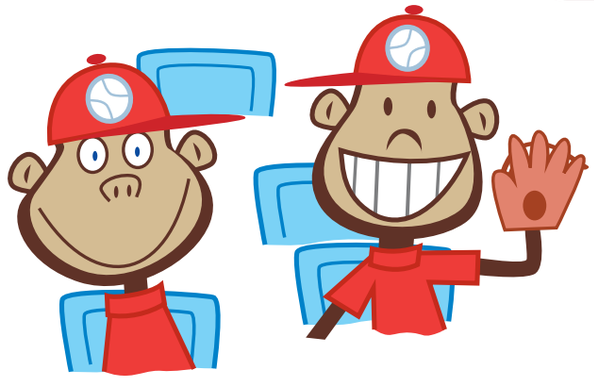

50 monkeys went to the baseball game.
There were only 38 seats left.
How many monkeys did not get a seat?

50 – 38 = _____

_____ monkeys did not get seats.

Problem Solved: Bar Model Math (Grade 2) © Scholastic Inc.