5.

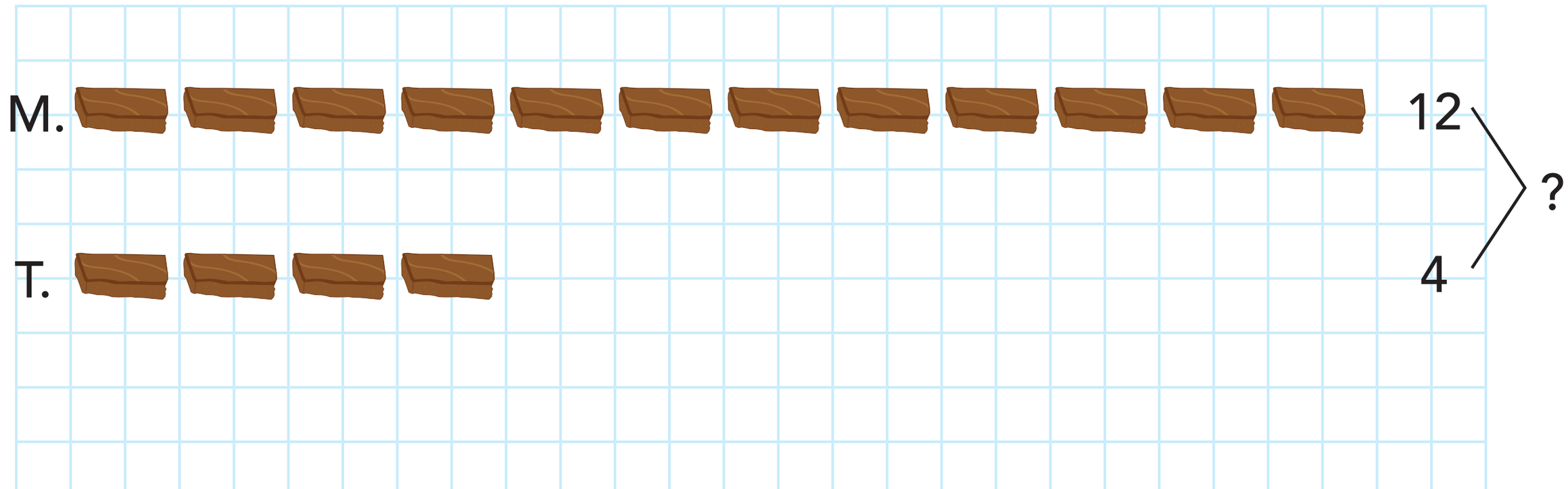

Boris made 12 brownie bricks on Monday.
He made 4 brownie bricks on Tuesday.
How many brownie bricks did he make altogether?

12 + 4 = _____

He made _____ brownie bricks altogether.

Problem Solved: Bar Model Math (Grade 2) © Scholastic Inc.

5.

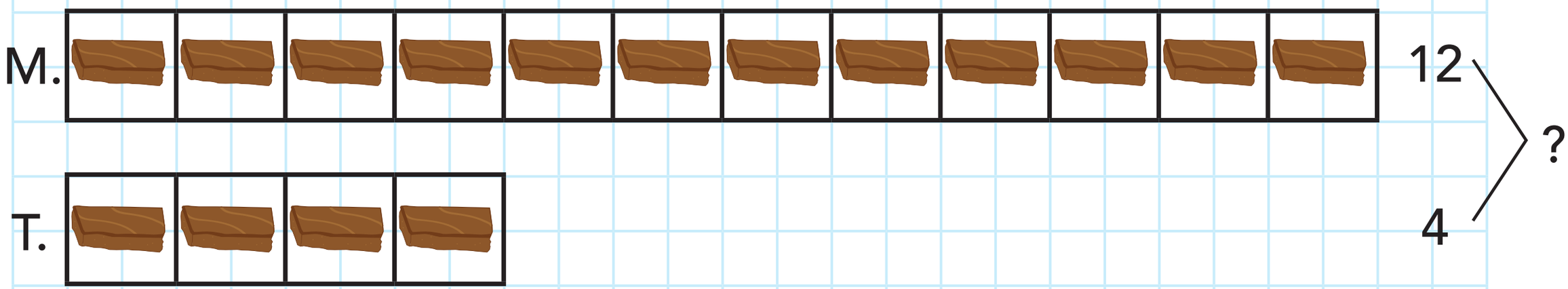

Boris made 12 brownie bricks on Monday.
He made 4 brownie bricks on Tuesday.
How many brownie bricks did he make altogether?

12 + 4 = _____

He made _____ brownie bricks altogether.

Problem Solved: Bar Model Math (Grade 2) © Scholastic Inc.

6.

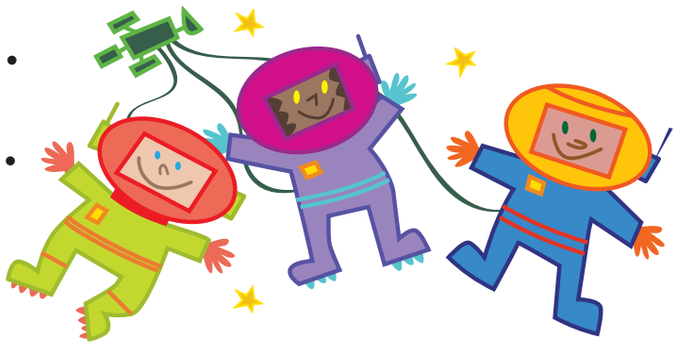

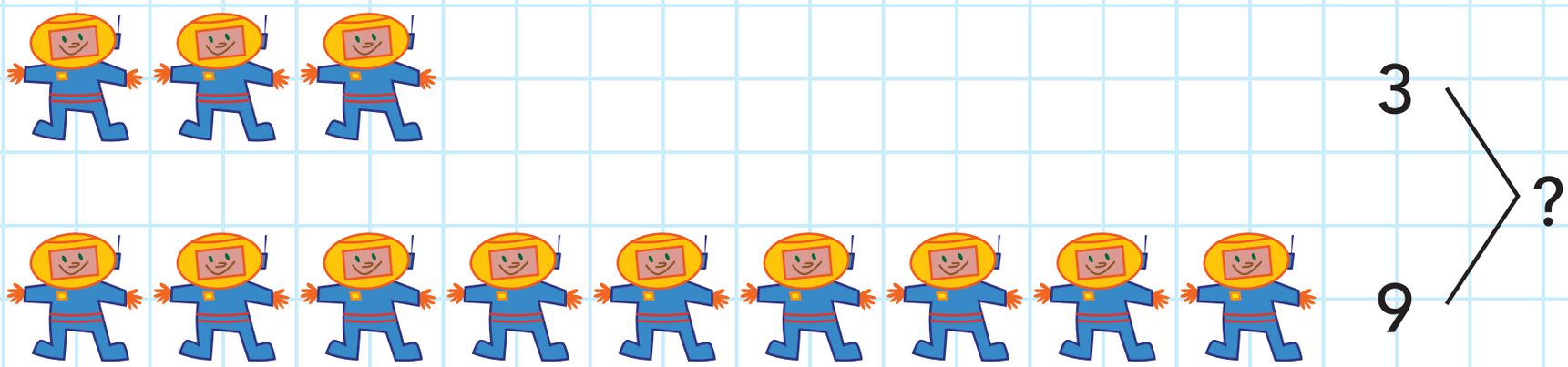

There were 3 astronauts at the space station. The next day 9 more astronauts joined them. How many astronauts are at the space station now?

3 + 9 = _____

There are _____ astronauts at the space station now.

Problem Solved: Bar Model Math (Grade 2) © Scholastic Inc.

6.

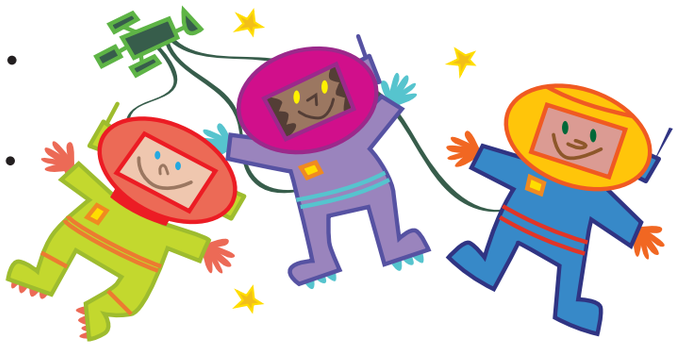

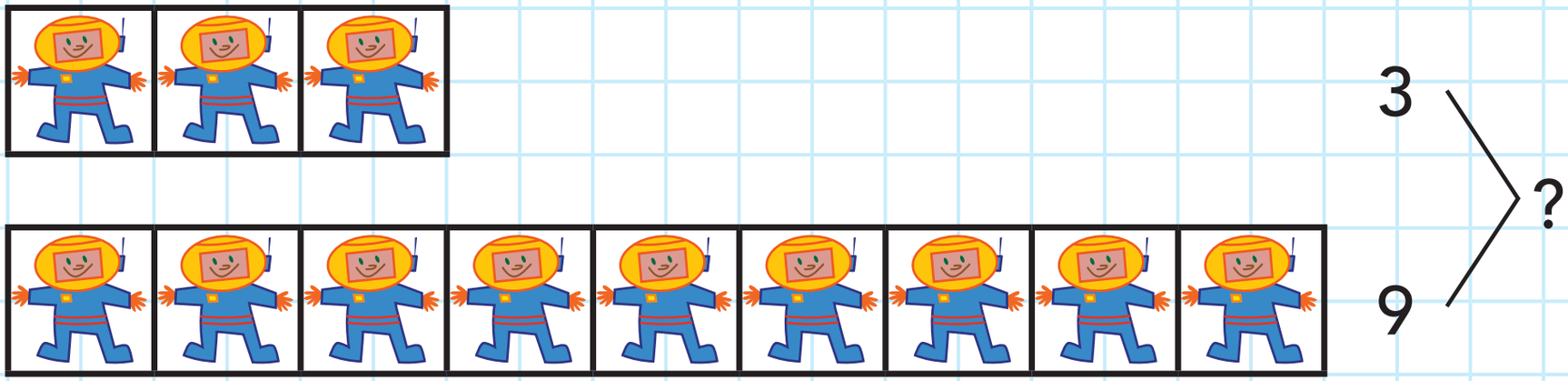

There were 3 astronauts at the space station. The next day 9 more astronauts joined them. How many astronauts are at the space station now?

3 + 9 = _____

There are _____ astronauts at the space station now.

Problem Solved: Bar Model Math (Grade 2) © Scholastic Inc.

7.

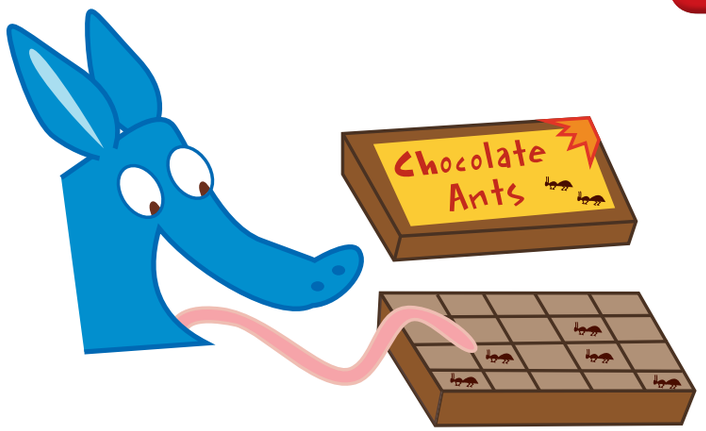

Arnie the aardvark ate 11 chocolate ants. Amy the aardvark ate 6 chocolate ants. How many chocolate ants did they eat altogether?

11 + 6 = _____

They ate _____ chocolate ants altogether.

Problem Solved: Bar Model Math (Grade 2) © Scholastic Inc.

8. There are 5 birds in the bed. There are 5 dogs in the sink. There are 5 cats in the tub. How many animals are there in all?

5 + 5 + 5 = _____

There are _____ animals in all.

Problem Solved: Bar Model Math (Grade 2) © Scholastic Inc.