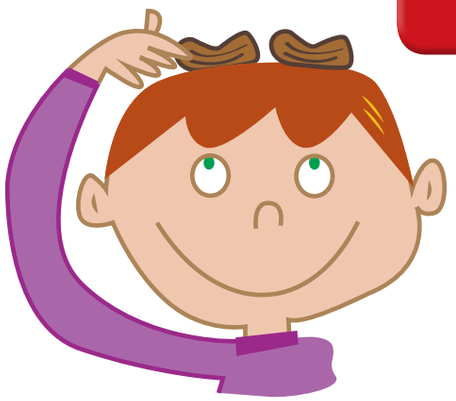

9.

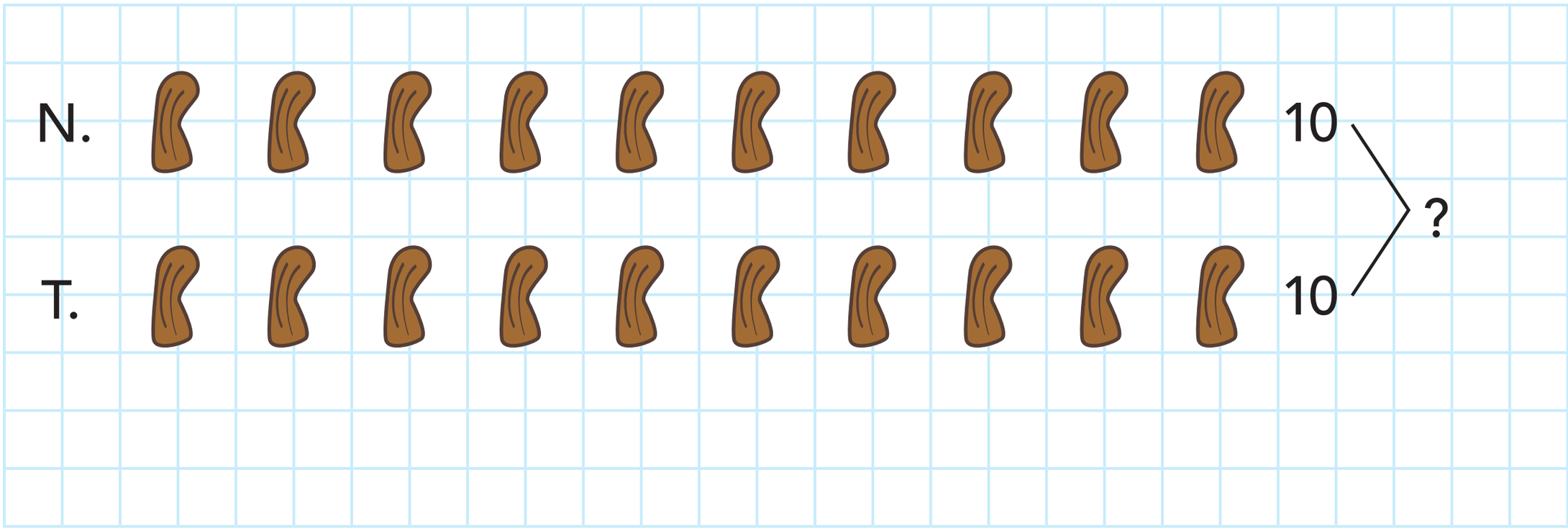

Ned placed 10 peanuts on his head. Ted placed 10 peanuts on his head. How many peanuts did the boys have on their heads altogether?

10 + 10 = _____

The boys had _____ peanuts on their heads altogether.

Problem Solved: Bar Model Math (Grade 2) © Scholastic Inc.

10.

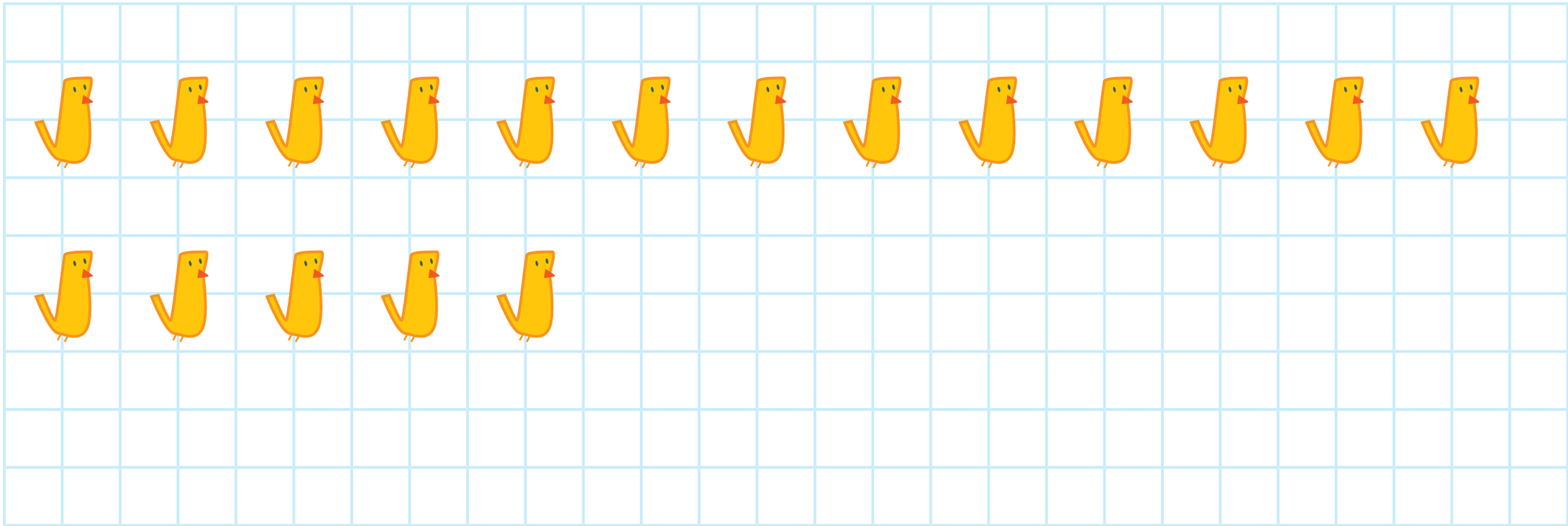

Billy Worm counted 13 birds. Willy Worm counted 5 birds. How many birds did they count altogether?

13 + 5 = _____

They counted _____ birds altogether.

Problem Solved: Bar Model Math (Grade 2) © Scholastic Inc.

11. The teacher found 2 marmots in Stan's desk.
She found 14 marmots in Jan's desk.
How many marmots did the teacher find?

2 + 14 = _____

The teacher found _____ marmots.

Problem Solved: Bar Model Math (Grade 2) © Scholastic Inc.

12.

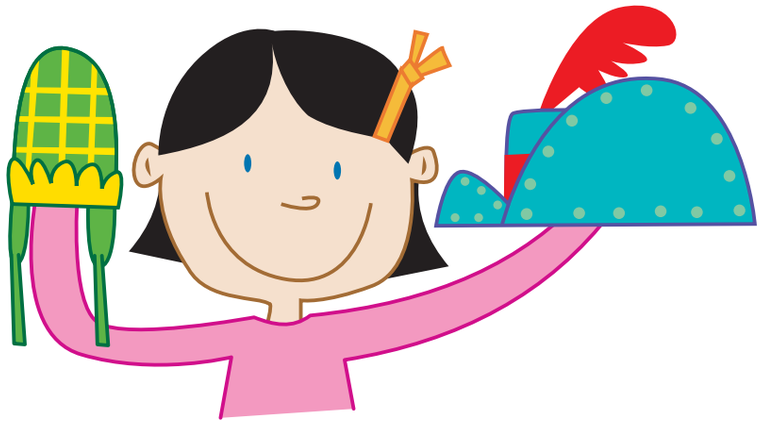

Fargo wanted to get hats for all her friends. She had 7 friends that were girls and 8 friends that were boys. How many hats does Fargo need?

7 + 8 = _____

Fargo needs _____ hats.

Problem Solved: Bar Model Math (Grade 2) © Scholastic Inc.