21.

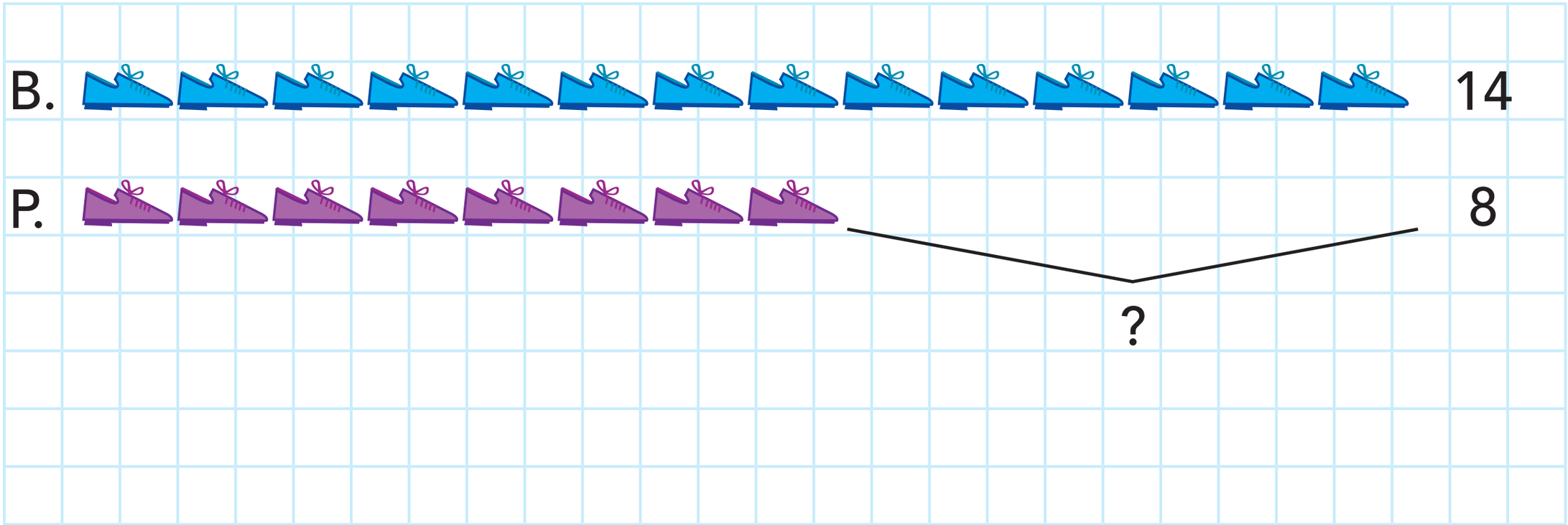

Clancy had 14 blue shoes. He had 8 purple shoes.
How many more blue shoes are there than purple shoes?

14 – 8 = _____

There are _____ more blue shoes than purple shoes.

Problem Solved: Bar Model Math (Grade 2) © Scholastic Inc.

22.

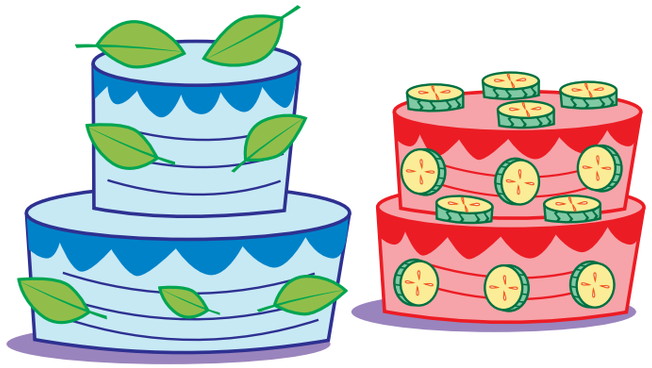

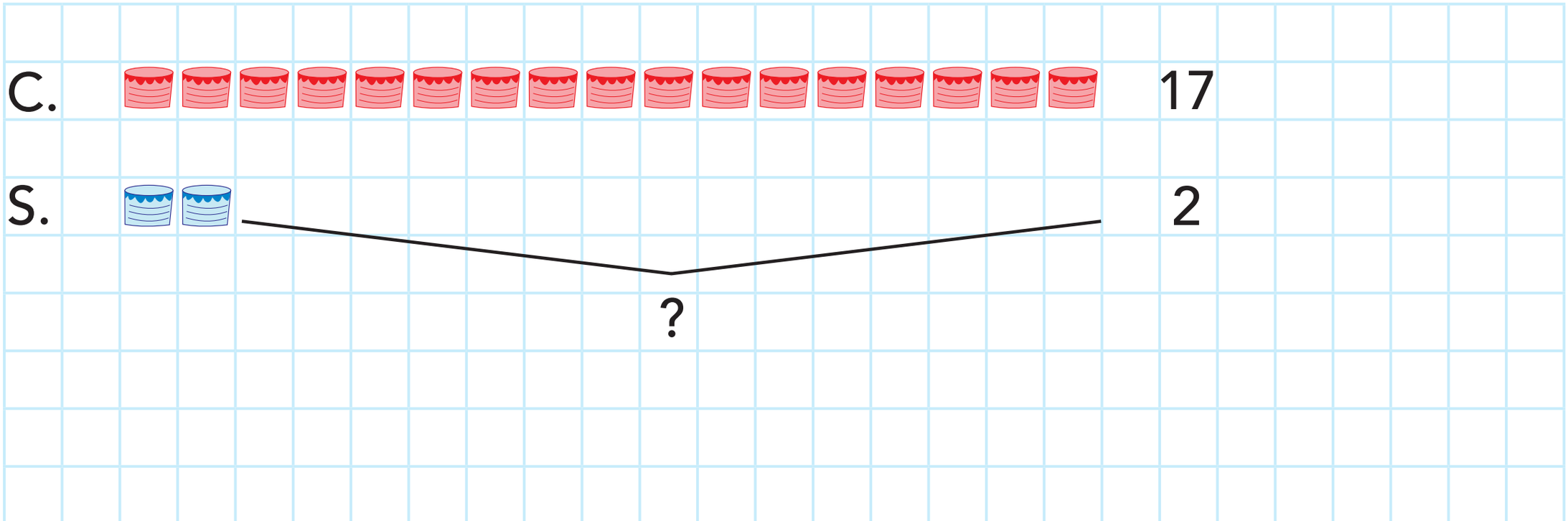

Chef Crumb baked 2 spinach cakes.
She baked 17 cucumber cakes.
What is the difference between the number of cucumber cakes and spinach cakes?

17 – 2 = _____

The difference between the number of spinach cakes and cucumber cakes is _____.

Problem Solved: Bar Model Math (Grade 2) © Scholastic Inc.

22.

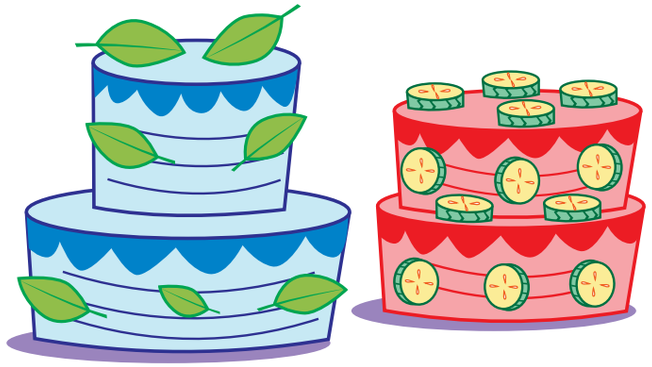

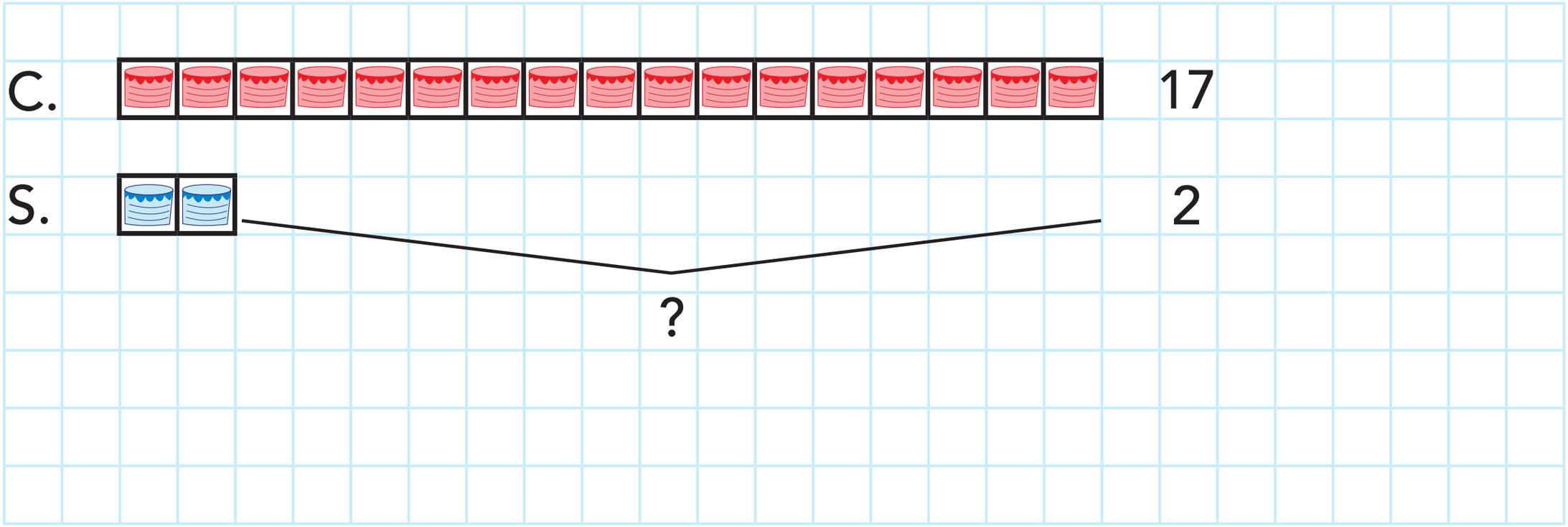

Chef Crumb baked 2 spinach cakes.
She baked 17 cucumber cakes.
What is the difference between the number of cucumber cakes and spinach cakes?

17 – 2 = _____

The difference between the number of spinach cakes and cucumber cakes is _____.

Problem Solved: Bar Model Math (Grade 2) © Scholastic Inc.

23.

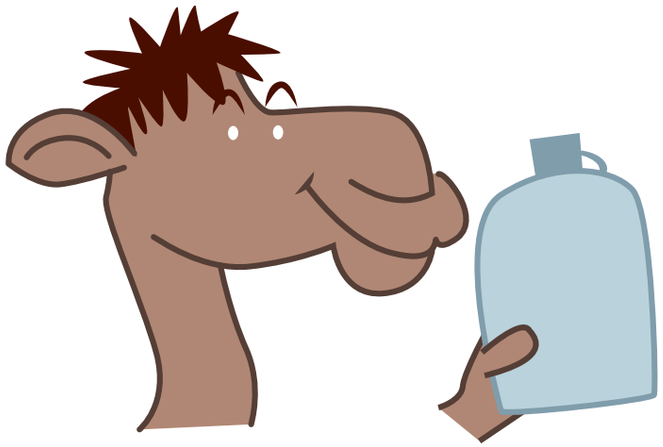

Carl the camel has 16 canteens of water. He has 9 canteens of lemonade. How many more canteens of water are there than canteens of lemonade?

16 – 9 = _____

There are _____ more canteens of water than there are of lemonade.

Problem Solved: Bar Model Math (Grade 2) © Scholastic Inc.

24. Cinderella had 12 magic mice who wore hats. 8 non-magic mice wore coats. How many more magic mice were there than non-magic mice?

12 – 8 = _____

There were _____ more magic mice than non-magic mice.

Problem Solved: Bar Model Math (Grade 2) © Scholastic Inc.