41. Jack's beanstalk was 118 feet high. The giant complained, so Jack cut off 65 feet. How tall is his beanstalk now?

The beanstalk is _____ feet high now.

Problem Solved: Bar Model Math (Grade 3) © Scholastic Inc.

42.

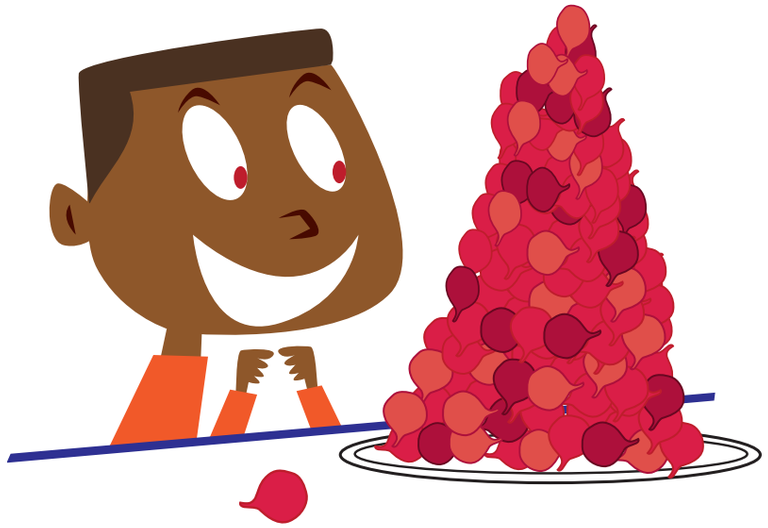

At the beginning of the 63rd Annual Rancho Radster Radish-Eating Contest, Junior Jammer had 737 radishes on his plate. When he was done, there were 292. How many radishes did he eat?

Junior ate _____ radishes.

Problem Solved: Bar Model Math (Grade 3) © Scholastic Inc.

43.

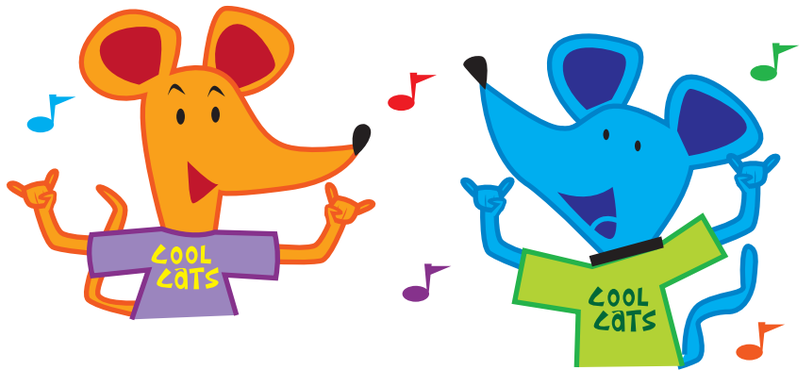

There were 421 mice at the concert. When the Cool Cats began to play, 393 left. How many mice were still at the concert?

There were _____ mice still at the concert.

Problem Solved: Bar Model Math (Grade 3) © Scholastic Inc.

44. The Custom Candy Car Company made 206 chocolate-covered cars. 117 of these had marshmallow wheels. The rest had cookie wheels. How many cars had cookie wheels?

_____ cars had cookie wheels.

Problem Solved: Bar Model Math (Grade 3) © Scholastic Inc.