49.

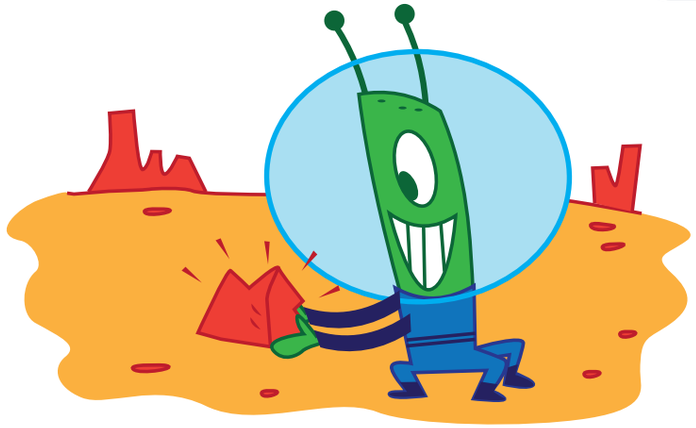

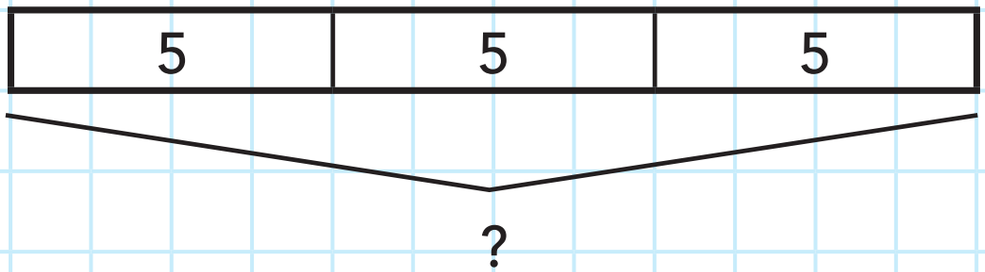

Zeno found 5 space rocks on Planet Vorp. He found 5 more on Planet Vlip and 5 more on Planet Vlop. How many space rocks did Zeno find in all?

5 + 5 + 5 = _____ OR 3 × 5 = _____

Zeno found _____ space rocks in all.

Problem Solved: Bar Model Math (Grade 3) © Scholastic Inc.

50. 15 Pluto Fish swam into Lemon Drop Lagoon. Each fish had 4 fins and 3 eyes. How many fins were there in all?

4 + 4 + 4 + 4 + 4 + 4 + 4 + 4 + 4 + 4 + 4 + 4 + 4 + 4 + 4 = _____

OR 15 × 4 = _____

There were _____ fins in all.

Problem Solved: Bar Model Math (Grade 3) © Scholastic Inc.

51. Ramona made 5 beet-and-whipped-cream casseroles.
She used 22 beets in each casserole.
How many beets did she use altogether?

22 + 22 + 22 + 22 + 22 = _____ OR 5 × 22 = _____

Ramona used _____ beets altogether.

Problem Solved: Bar Model Math (Grade 3) © Scholastic Inc.

52.

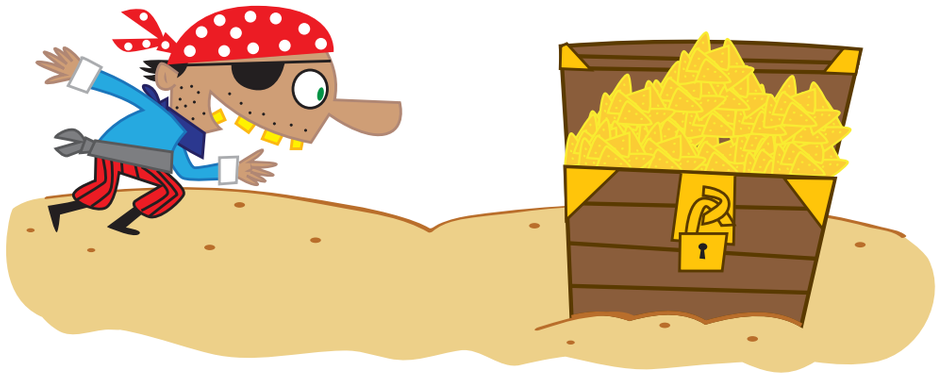

Jolly Jake the pirate had 16 treasure chests. Each chest had 3 pounds of taco chips in it. How many pounds of taco chips did Jake have in all?

3 + 3 + 3 + 3 + 3 + 3 + 3 + 3 + 3 + 3 + 3 + 3 + 3 + 3 + 3 + 3 = _____

OR 16 × 3 = _____

Jake had _____ pounds of taco chips.

SCHOLASTIC

Problem Solved: Bar Model Math (Grade 3) © Scholastic Inc.