5.

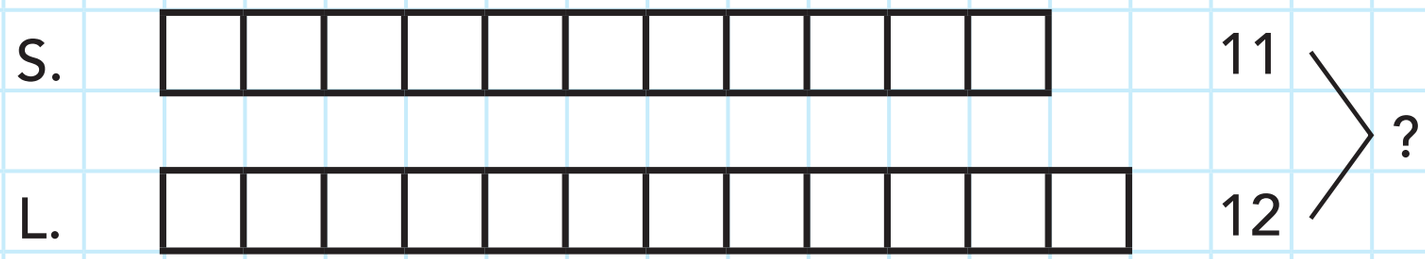

Sue has 11 stinky stickers. Lou has 12 stinky stickers.
They put their stinky stickers together.
How many stinky stickers do they have in all?

11 + 12 = _____

They have _____ stinky stickers in all.

Problem Solved: Bar Model Math (Grade 3) © Scholastic Inc.

6.

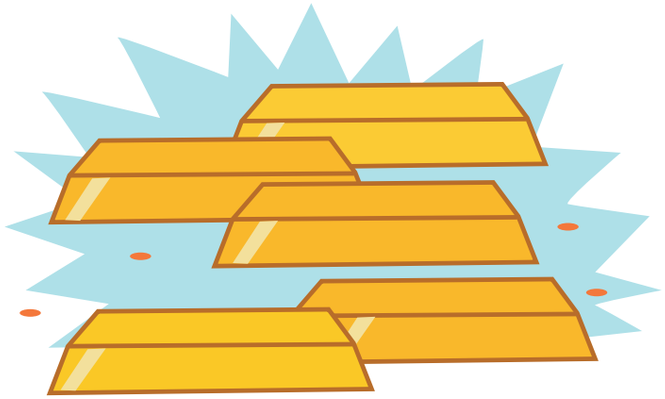

25 miners found 15 tons of gold in Crumbly Cave. They found 13 tons of gold in Cutesy Cave. How many tons of gold did they find in all?

15 + 13 = _____

They found _____ tons of gold in all.

Problem Solved: Bar Model Math (Grade 3) © Scholastic Inc.

7.

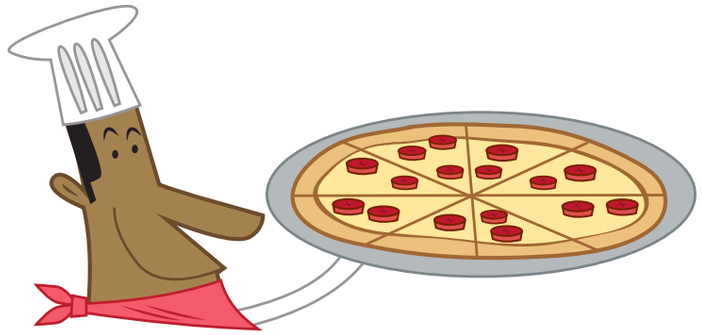

Uncle Oregano made 19 banana pizzas.
Aunt Olive made 16 pomegranate pizzas.
How many pizzas did they make altogether?

19 + 16 = _____

They made _____ pizzas altogether.

Problem Solved: Bar Model Math (Grade 3) © Scholastic Inc.

8. There are 8 birds in the bed. There are 8 dogs in the sink. There are 8 cats in the tub. How many animals are there in all?

8 + 8 + 8 = _____

There are _____ animals in all.

Problem Solved: Bar Model Math (Grade 3) © Scholastic Inc.