9.

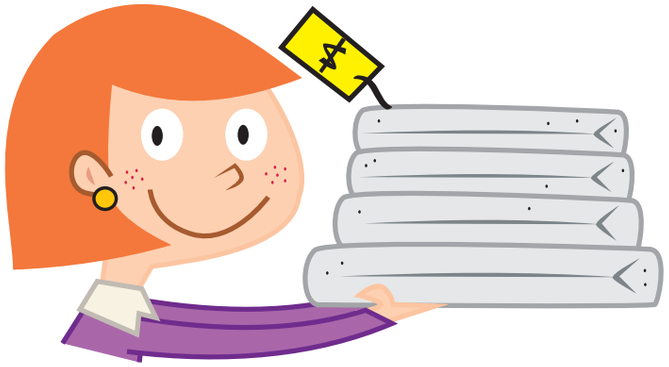

Mrs. Mud bought 25 towels at DullMart. Mr. Mud bought 16 towels at SmallMart. How many towels did the Muds buy altogether?

25 + 16 = _____

The Muds bought _____ towels altogether.

Problem Solved: Bar Model Math (Grade 3) © Scholastic Inc.

9.

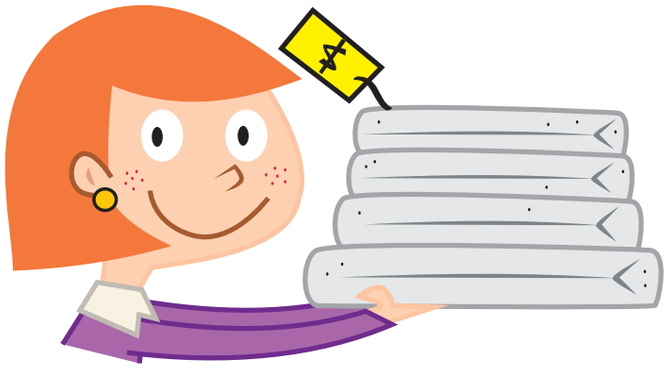

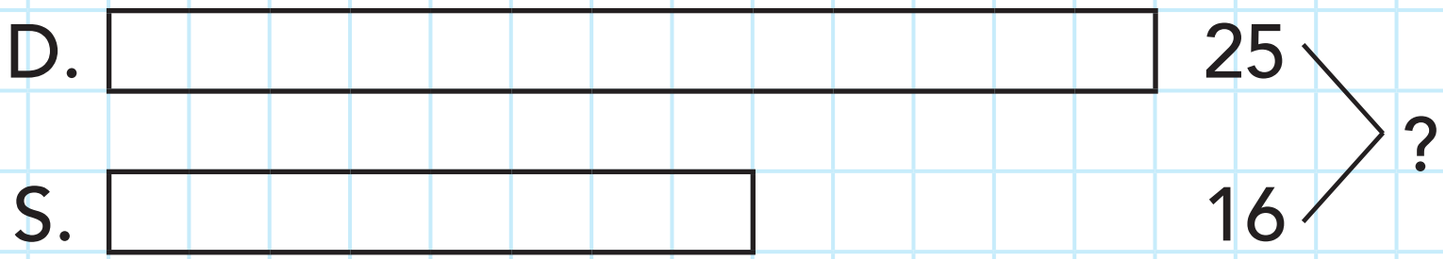

Mrs. Mud bought 25 towels at DullMart. Mr. Mud bought 16 towels at SmallMart. How many towels did the Muds buy altogether?

25 + 16 = _____

The Muds bought _____ towels altogether.

Problem Solved: Bar Model Math (Grade 3) © Scholastic Inc.

10. Smedley's kickball team drank 24 cans of Kookie Cola.
Cindy's team drank 27 cans of Kookie Cola.
How much Kookie Cola did the teams drink in all?

24 + 27 = _____

The teams drank _____ cans of Kookie Cola in all.

Problem Solved: Bar Model Math (Grade 3) © Scholastic Inc.

11. The teacher found 39 weasels in the coat closet.
She found 41 weasels in the cafeteria.
How many weasels did the teacher find in all?

39 + 41 = _____

The teacher found _____ weasels in all.

Problem Solved: Bar Model Math (Grade 3) © Scholastic Inc.

12.

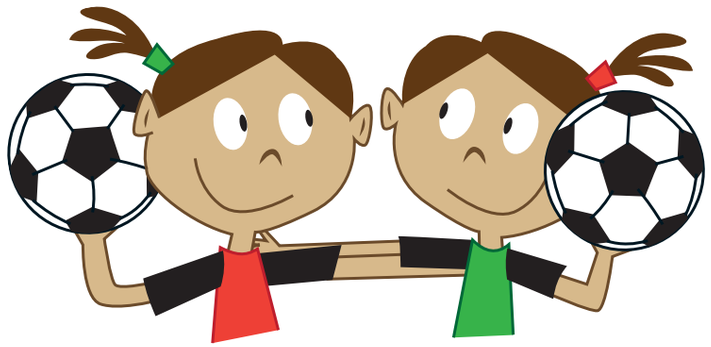

Filomena Football kicked a soccer ball 68 times. Her sister Frederica kicked a soccer ball 34 times. How many times did the girls kick the soccer ball in all?

68 + 34 = _____

The girls kicked the soccer ball _____ times in all.

Problem Solved: Bar Model Math (Grade 3) © Scholastic Inc.