13.

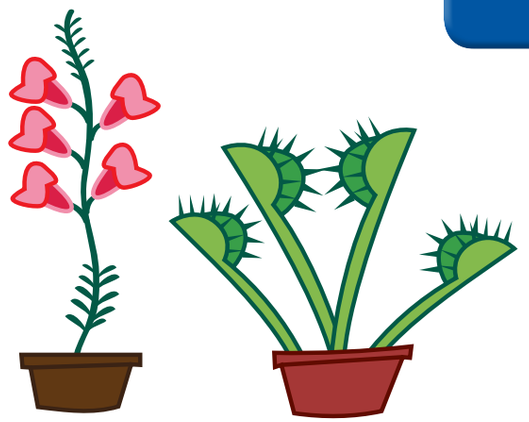

Petunia Greenthumb grew 51 snapdragons. Percival Gardenguy grew 39 Venus flytraps. How many plants did they grow altogether?

They grew _____ plants altogether.

Problem Solved: Bar Model Math (Grade 3) © Scholastic Inc.

14. The Tango Triplets played Pin the Tail on the Fridge. Tip scored 25 points. So did Tanya. Tiffany scored 26. How many points did the triplets score altogether?

The triplets scored _____ points altogether.

Problem Solved: Bar Model Math (Grade 3) © Scholastic Inc.

15. Mickey Martian has 47 cats in his spaceship. He has 48 dogs. How many pets does he have in his spaceship altogether?

Mickey has _____ pets in his spaceship altogether.

Problem Solved: Bar Model Math (Grade 3) © Scholastic Inc.

16.

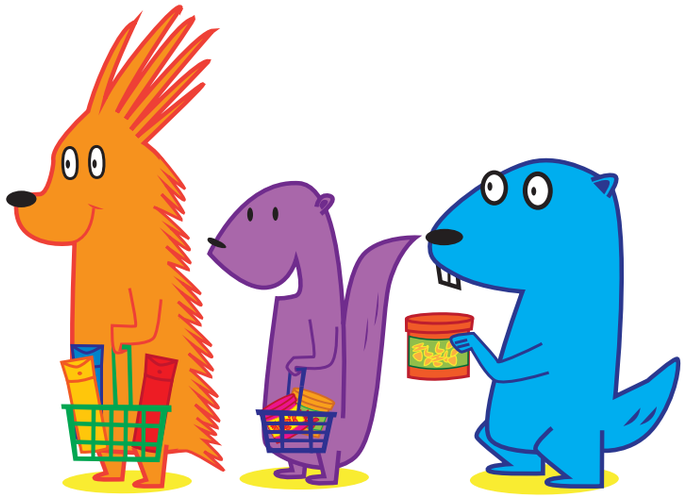

Rocko sold 77 cans of mixed nuts to the groundhogs. He sold 17 cans of mixed nuts to the squirrels. He sold 12 cans of hair spray to the porcupines. How many cans of mixed nuts did Rocko sell in all?

Rocko sold _____ cans of mixed nuts in all.

Problem Solved: Bar Model Math (Grade 3) © Scholastic Inc.