21.

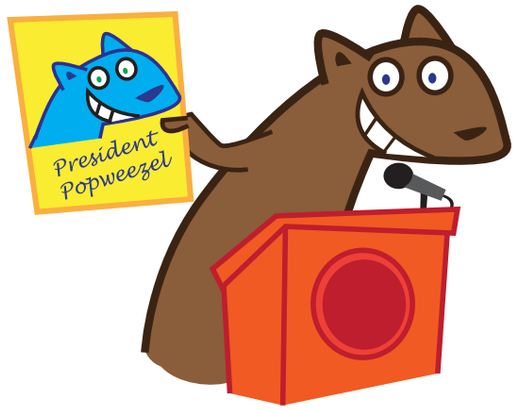

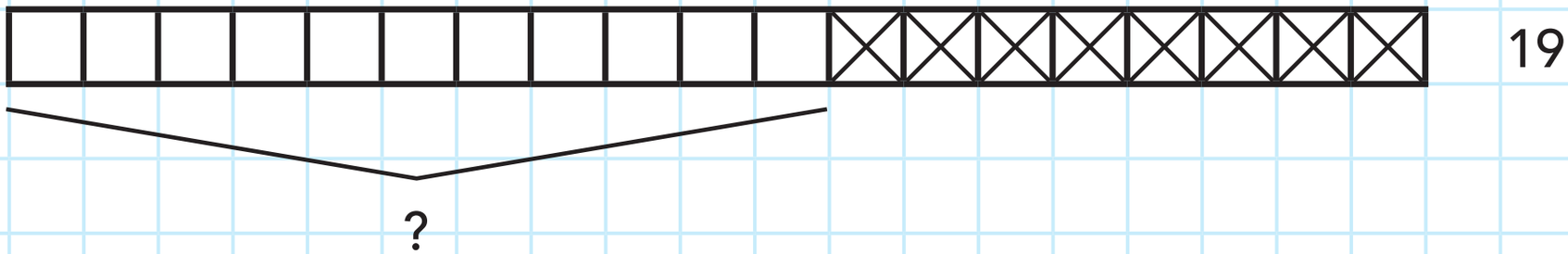

President Popweezle signed 19 photos.
He gave out 8 to muskrats at a rally.
How many photos does he have left?

19 – 8 = _____

President Popweezle has _____ photos left.

Problem Solved: Bar Model Math (Grade 3) © Scholastic Inc.

22. Chef Cherise baked 16 Boo Boo Fruit pies for the class picnic. She also baked 12 Fandango Fruit pies. What is the difference in the number of pies?

16 – 12 = _____

The difference in the number of pies is _____.

Problem Solved: Bar Model Math (Grade 3) © Scholastic Inc.

23. Ronaldo had 22 parakeets. 17 went to college.
How many parakeets are still with Ronaldo?

22 – 17 = _____

There are _____ parakeets still with Ronaldo.

Problem Solved: Bar Model Math (Grade 3) © Scholastic Inc.

24.

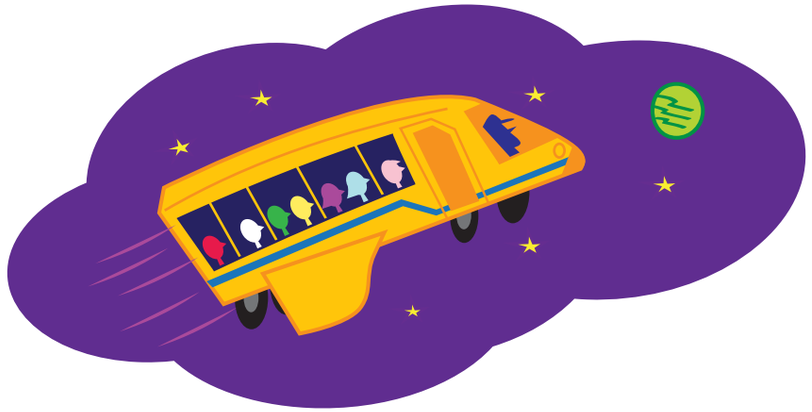

There were 21 seats on the rocket bus to Mars. 15 were filled. How many seats were empty?

21 – 15 = _____

_____ seats were empty.

Problem Solved: Bar Model Math (Grade 3) © Scholastic Inc.