17.

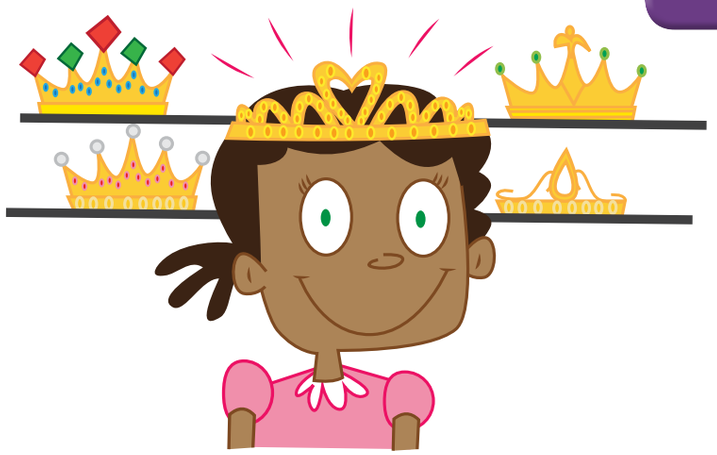

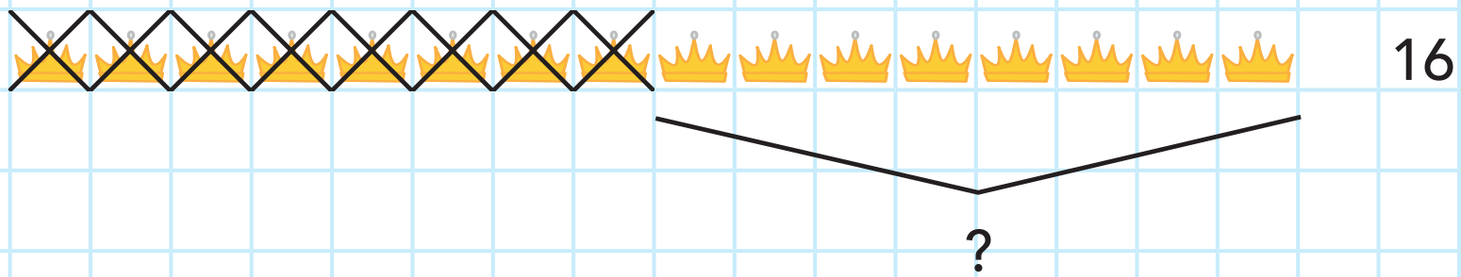

Princess Serena Sweetness got 16 tiaras for her 16th birthday. She kept one for each day of the week plus an extra. The rest she gave to her cousins. How many tiaras does she have left?

16 – 8 = _____

Princess Serena has _____ tiaras left.

Problem Solved: Bar Model Math (Grade 4) © Scholastic Inc.

18.

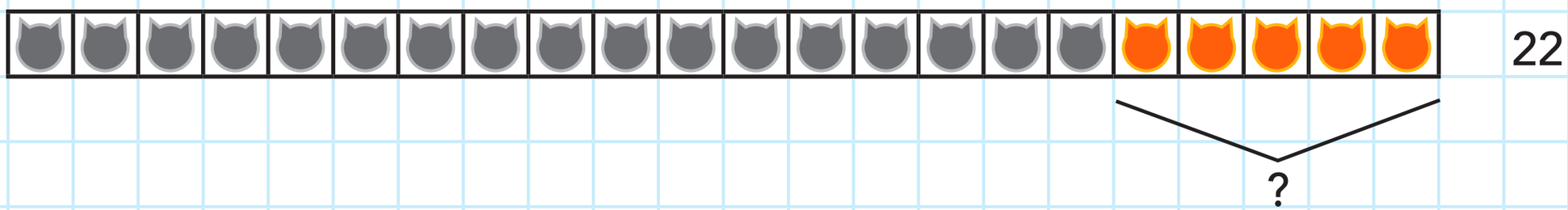

Dr. Freda Feline, the vet, had 22 cat patients in her office on Friday. There were 17 black cats. The rest were orange cats. How many were orange cats?

22 – 17 = _____

There were _____ orange cats.

Problem Solved: Bar Model Math (Grade 4) © Scholastic Inc.

19. Melvin Messup made 25 mud pies. He sold 13 of them for $1.50 each. How many mud pies does he have left?

25 – 13 = _____

Melvin has _____ mud pies left.

Problem Solved: Bar Model Math (Grade 4) © Scholastic Inc.

20.

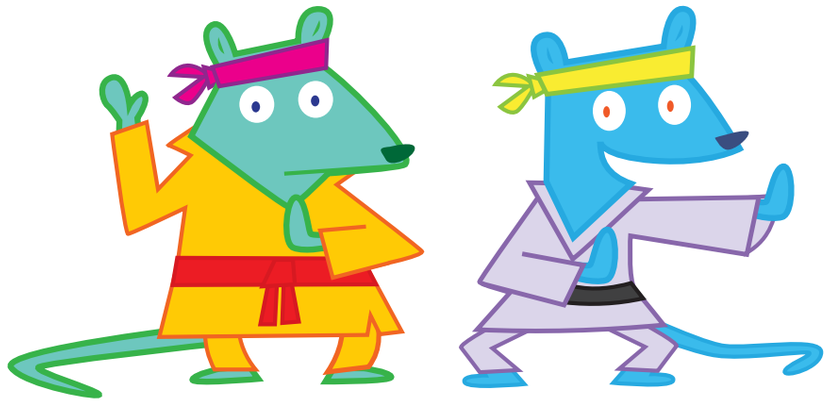

There were 21 gerbils who signed up for karate class. 5 got their black belts. The rest did not. How many gerbils did not get a black belt?

21 – 5 = _____

_____ gerbils did not get a black belt.

Problem Solved: Bar Model Math (Grade 4) © Scholastic Inc.