25.

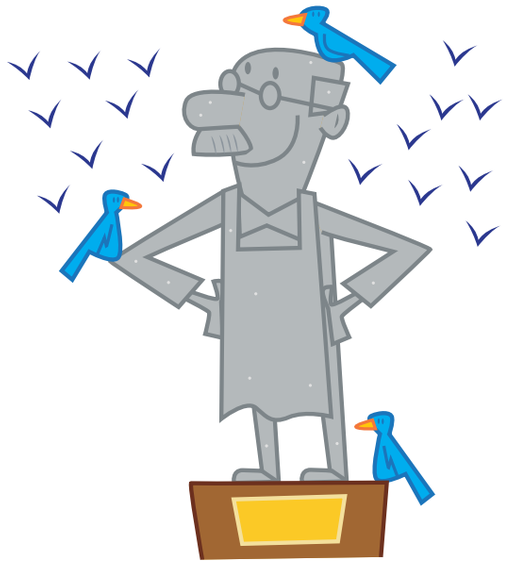

The statue of Ivan Krunchemup, creator of Crispy Krunchy Cereal, stands on top of the Crispy Krunchy Factory. There were 84 birds sitting on Ivan's head. When the lunch whistle blew, 55 birds flew away. How many birds were left?

84 – 55 = _____

There were _____ birds left.

Problem Solved: Bar Model Math (Grade 4) © Scholastic Inc.

26. In the finals of the International Hopscotch Championships, the New York Yaks scored 301 points. The Philadelphia Fiddlers scored 195 points. How many more points did the Yaks score than the Fiddlers?

301 – 195 = _____

The Yaks scored _____ more points than the Fiddlers.

Problem Solved: Bar Model Math (Grade 4) © Scholastic Inc.

27. The mice had a convention behind the refrigerator. 150 mice attended. 64 brought cheese. The rest brought crackers. How many mice brought crackers?

150 – 64 = _____

_____ mice brought crackers.

Problem Solved: Bar Model Math (Grade 4) © Scholastic Inc.

28.

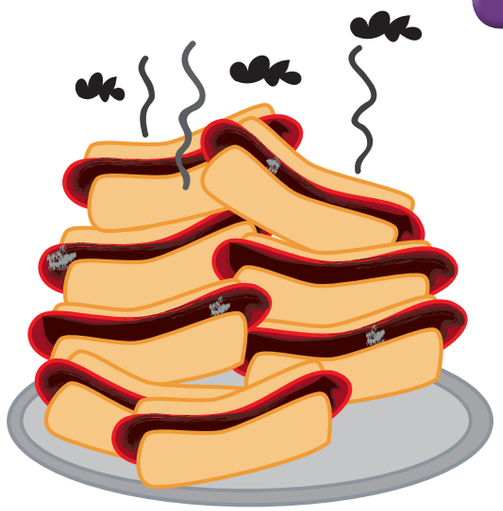

Frank N. Furter bought 712 hot dogs for his company barbecue. He started cooking, but was also watching *Celebrity Chefs of Saturn* on his TV, and ended up burning 536 of the hot dogs. How many hot dogs did not get burned?

712 – 536 = _____

_____ hot dogs did not get burned.

Problem Solved: Bar Model Math (Grade 4) © Scholastic Inc.